Name: _____ Computing ID: _____

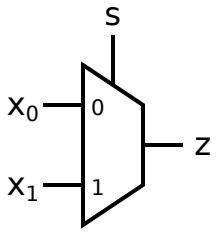

Recall that a 2-input mux

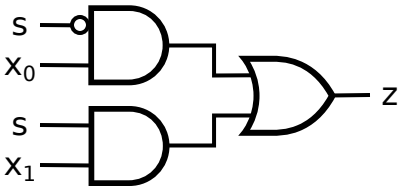

can be built from basic gates:

Consider this 4-input mux:

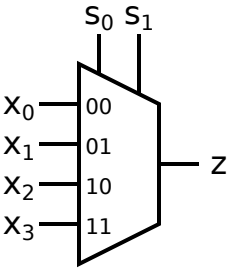


Draw the basic gates needed to build it:

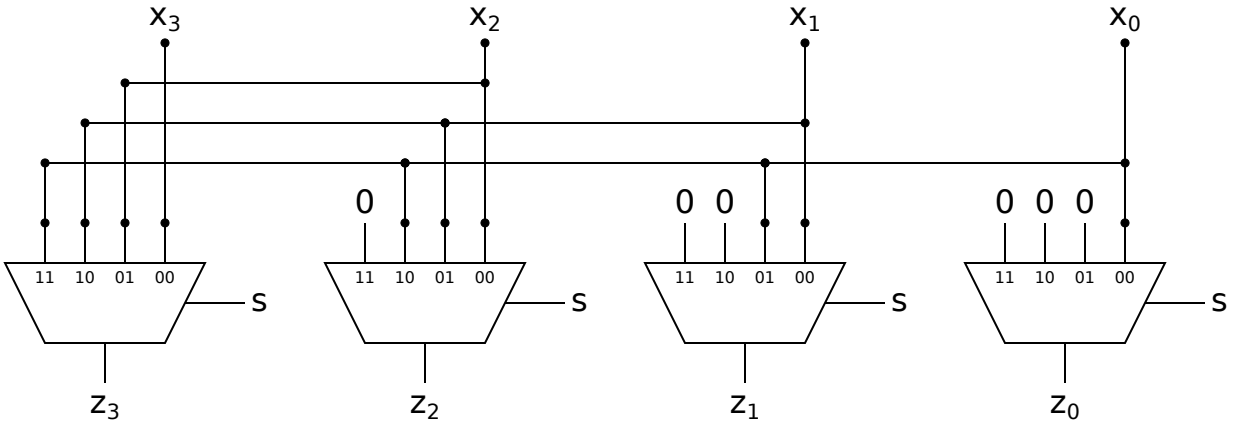

The following circuit implements a 4-bit left-shift, z = x << s. Dots are used to show where wires join as opposed to crossing over each other without touching.

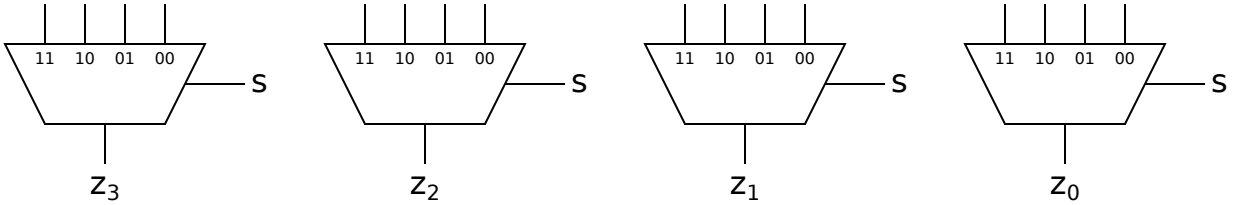

Complete the following diagram to implement sign-extending right-shift, z = x >> s. Use dots, etc, similarly to the example diagram above.